Place Value Test

Name_____ Date_____

Complete the sentences below.

1.

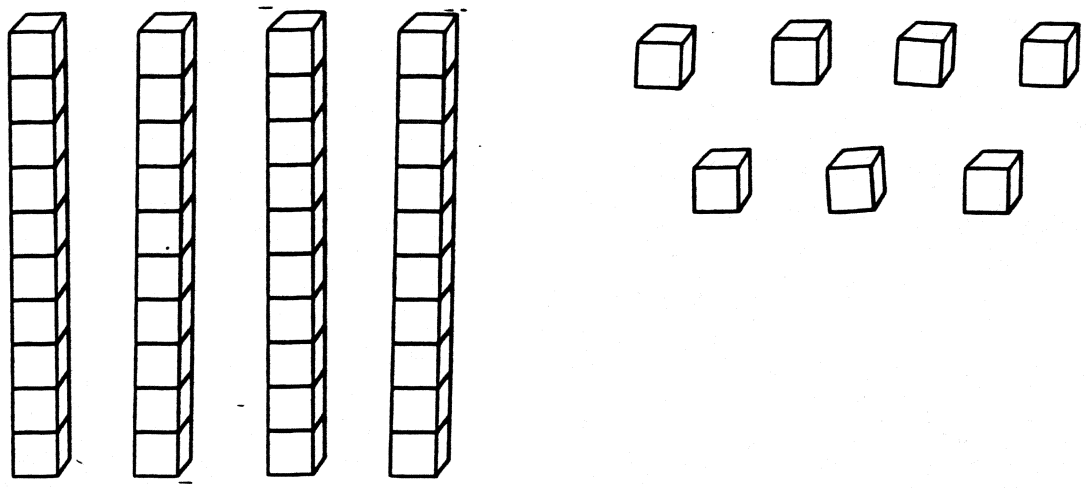

There are _____ tens.

There are _____ ones.

There are _____ blocks in all.

2.

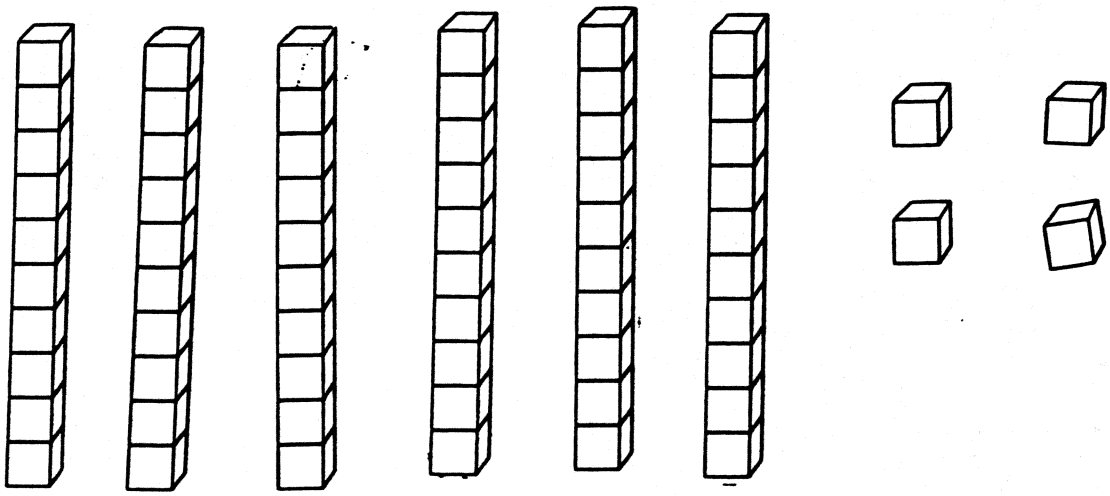

There are _____ tens.

There are _____ ones.

There are _____ blocks in all.

3. Write the number that has 3 in the tens place and 5 in the ones place.

_____

4. Write the number that has 7 in the ones place and 6 in the tens place.

_____

5. Write the number that has 2 in the tens place and 8 in the ones place.

_____

Now add 3 to the ones place. What number do you get?_____

Did you need to make a trade? yes no

6.

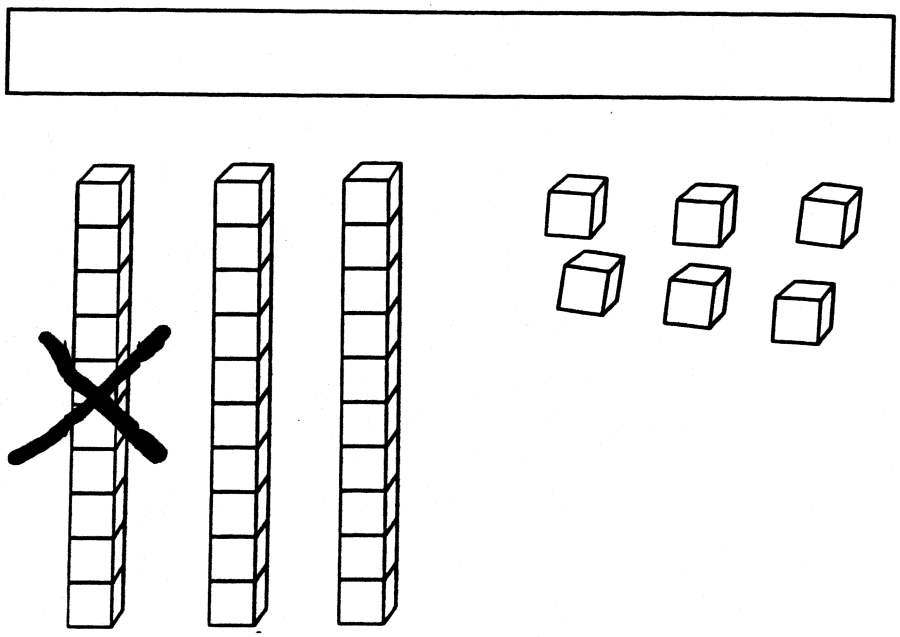

Write a number sentence to describe this picture.

7. Fill in the blanks below counting by tens up to 100.

____ ____ ____ ____ ____ ____ ____ ____ ____ ____

Name _____ Date _____

Place Value with Rods

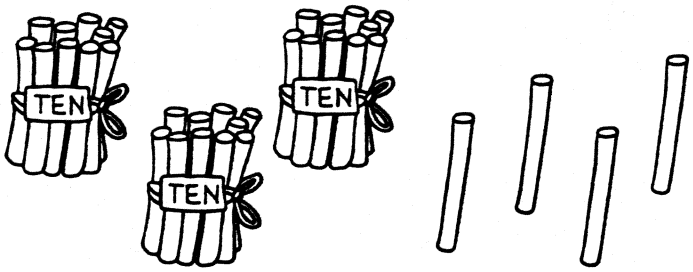

Fill in the blanks with the correct number of tens and ones. Then write the total.

3 tens 4 ones 34 TOTAL

1.

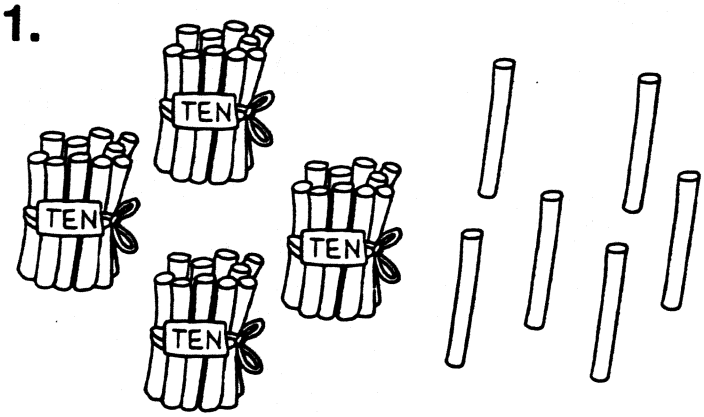

_____tens _____ones _____TOTAL

2.

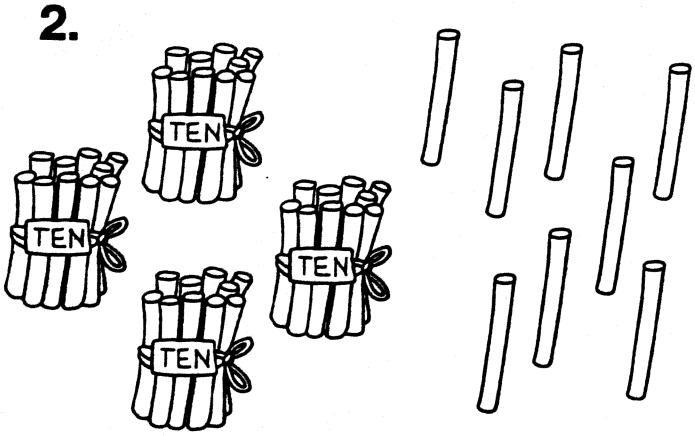

_____tens _____ones _____TOTAL

3.

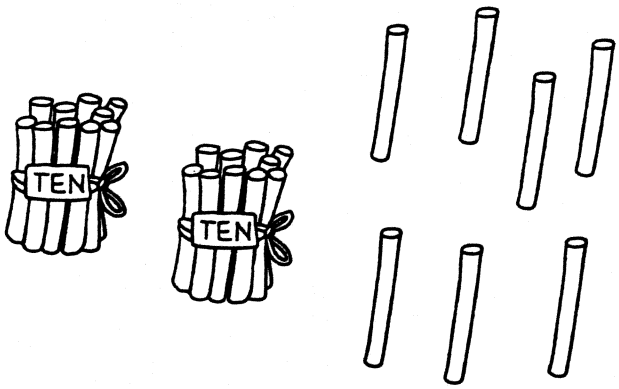

_____tens _____ones _____TOTAL

4.

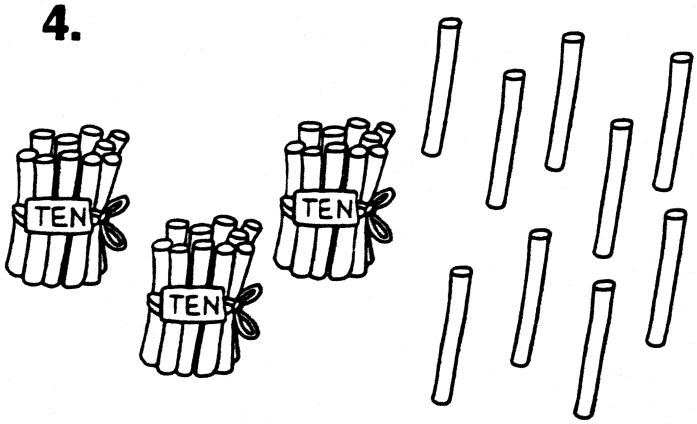

_____tens _____ones _____TOTAL

5.

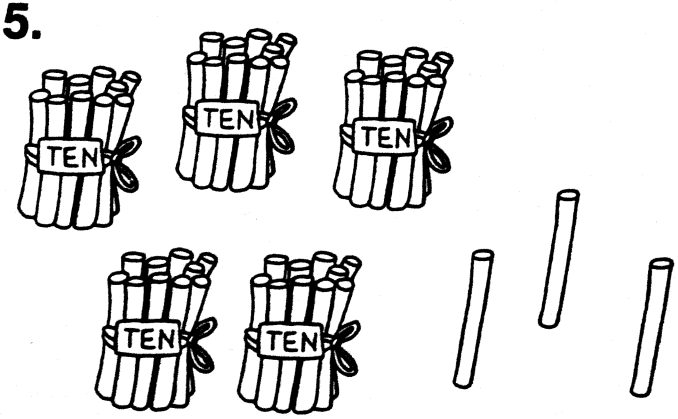

_____tens _____ones _____TOTAL

© Rainbow Bridge Publishing reproducible www.rbpbooks.com Math Connection Series - Grade 1